Cupid's Heart Math

Name: _____

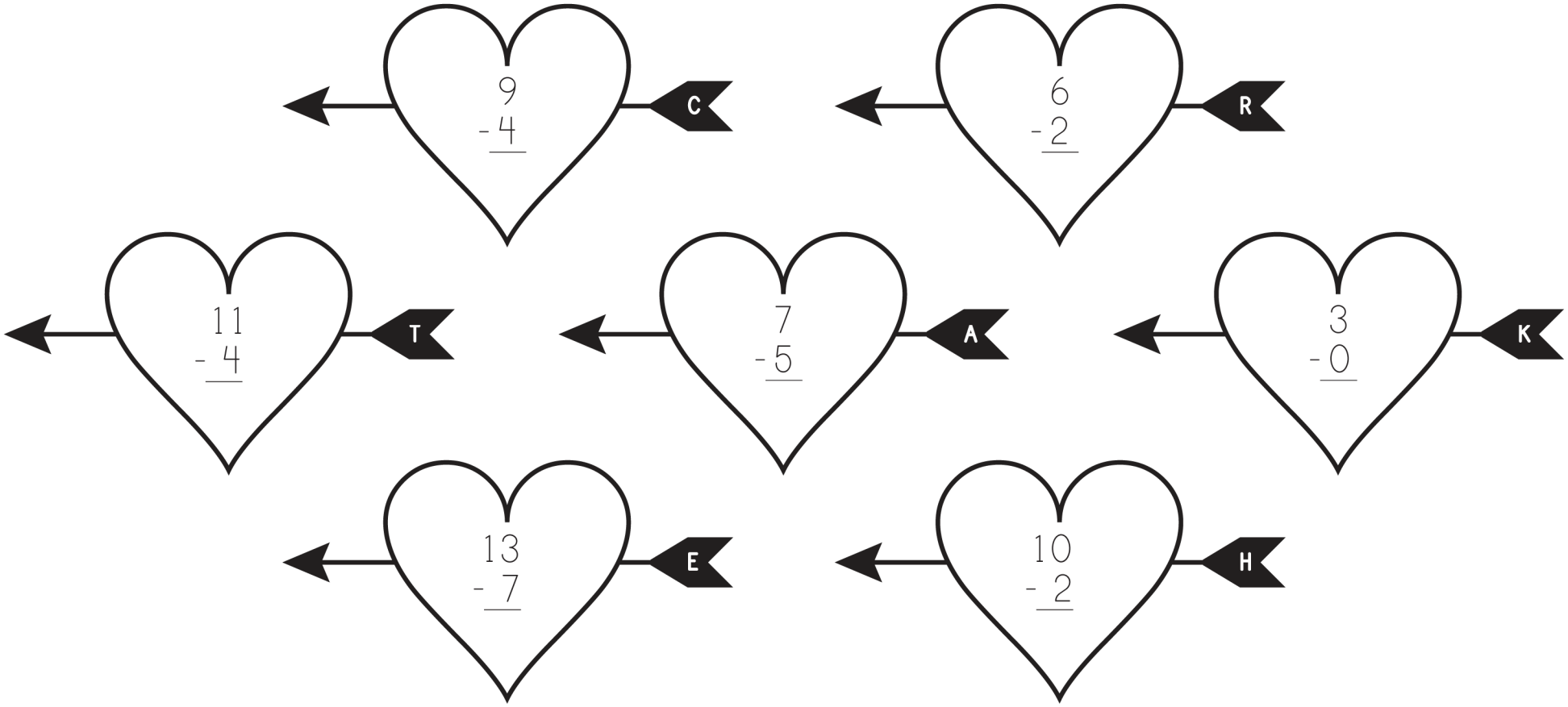

INSTRUCTIONS: Subtract the numbers in each heart. Matching your answers with the numbers in the riddle box below, use the letter on each arrow to decode the silly Valentine's riddle.

What killed Cupid?

____	____	____	____	____	____	____	____	____	____	____	____
2	8	6	2	4	7	2	7	7	2	5	3

PAGING SUPERMOM!
WWW.PAGINGSUPERMOM.COM
© Copyright 2013, free for non-commercial use
All other rights reserved